5. Complète le tableau de mesure suivant:

t (min)	0	1	2	3	4	5	6	7	8	9	10
État de l'eau (L ou G)											
T(°C)											
	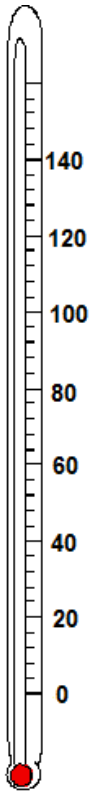	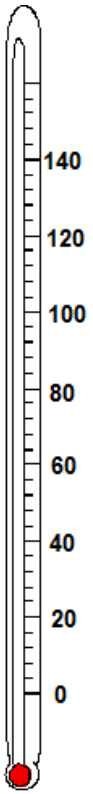	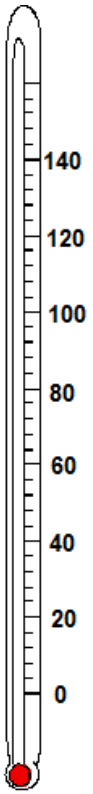	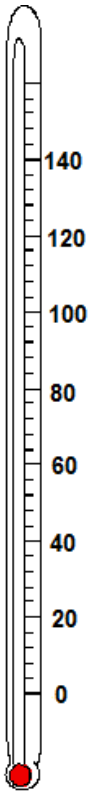	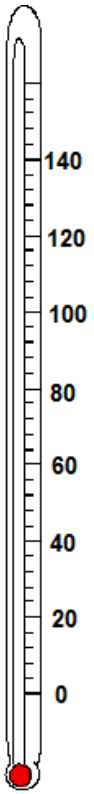	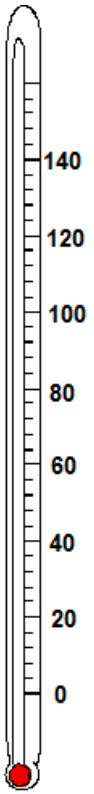	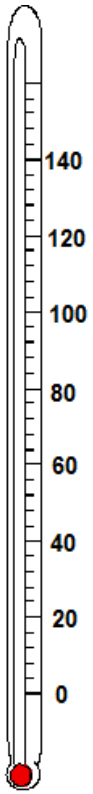	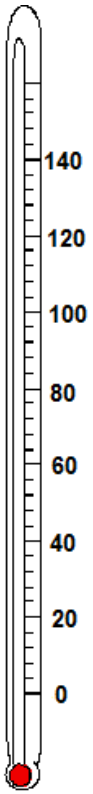	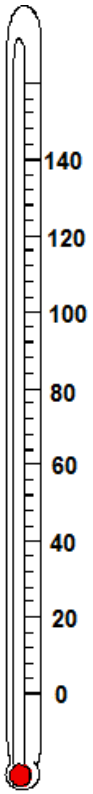	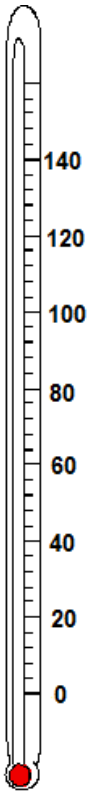	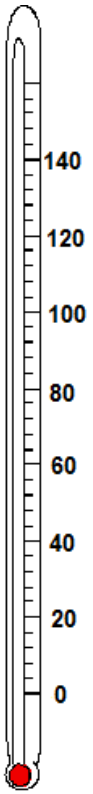

t (min)	11	12	13	14	15	16	17	18	19	20	21
État de l'eau (L ou G)											
T(°C)											
	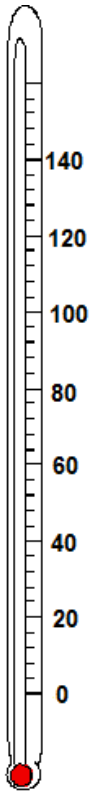	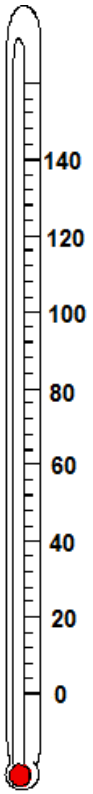	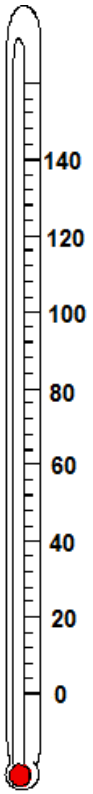	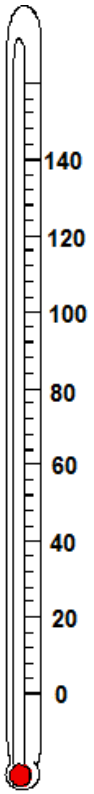	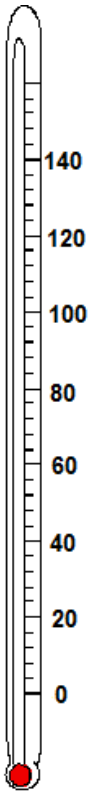	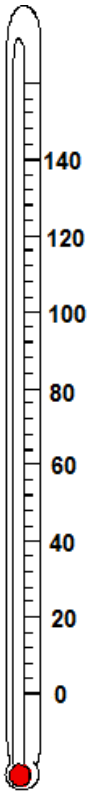	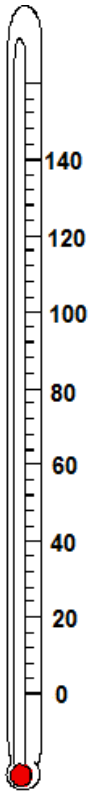	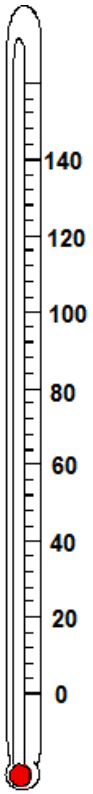	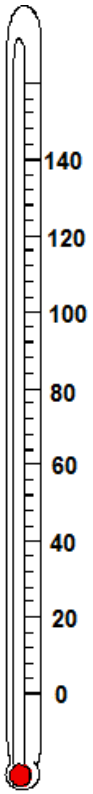	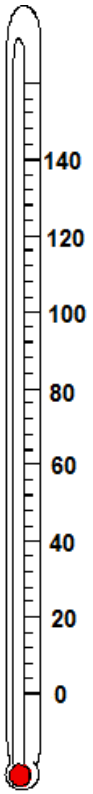	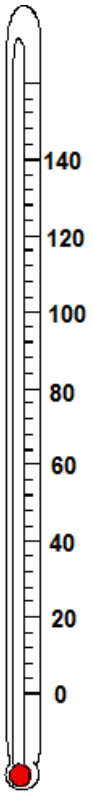